Monster Math

Name _____

Compare each group of monsters below. Write **<** (less than), **>** (greater than), or **=** (equal to) on the lines provided.

1. 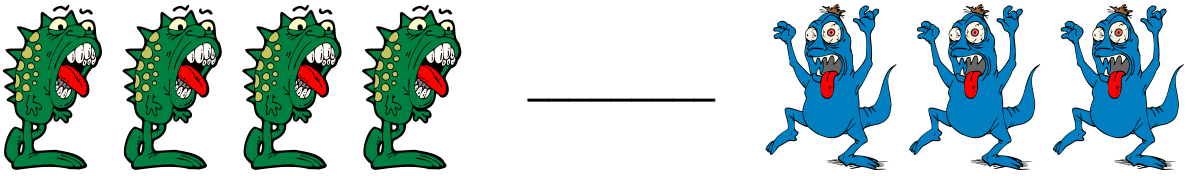

2. 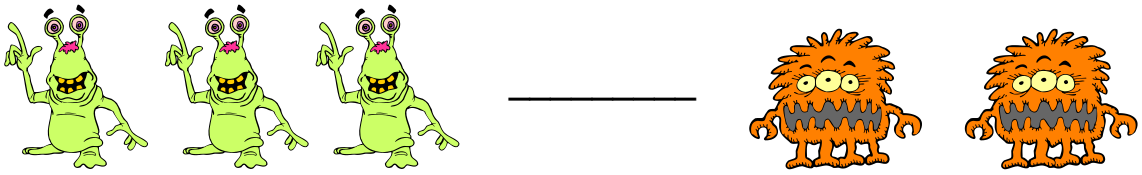

3. 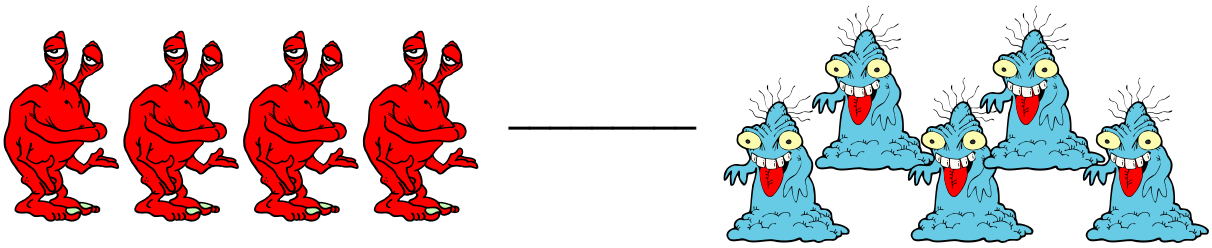

4. 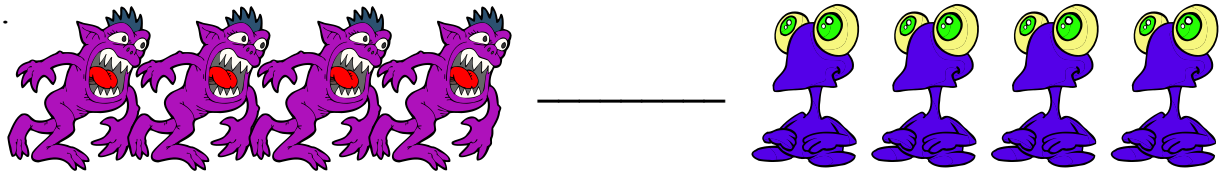

5. 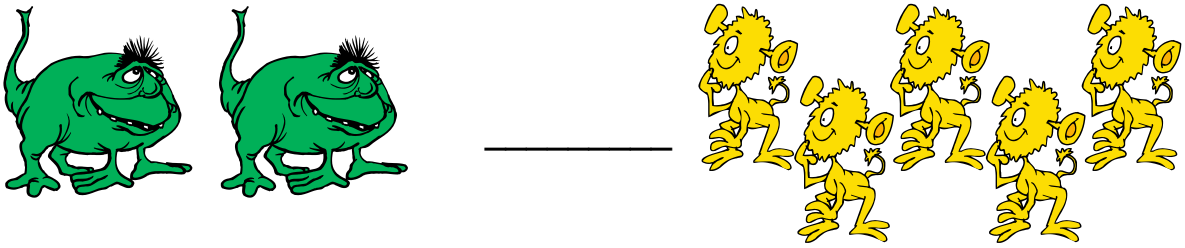

Copyright Professional Development Institute
Permission to Reproduce for One Teacher's Use